Centro Educacional
Fernando de Aragón

Guía N° 3

Asignatura	Matemática
Curso	1° D
Profesora	Dagnny Campos
OA	**(OA 1)** Contar números naturales del 0 al 100, de 1 en 1, de 2 en 2, de 5 en 5 y de 10 en 10, hacia adelante y hacia atrás, empezando por cualquier número menor que 100.
Contenido	Números hasta 20

Escribe tu nombre:
_____

I.- Observa la recta numérica y cuenta en voz alta de 1 en 1.

1	**2**	**3**	**4**	**5**	**6**	**7**	**8**	**9**	**10**
11	**12**	**13**	**14**	**15**	**16**	**17**	**18**	**19**	**20**

II.- Cuenta y escribe los números como corresponden.

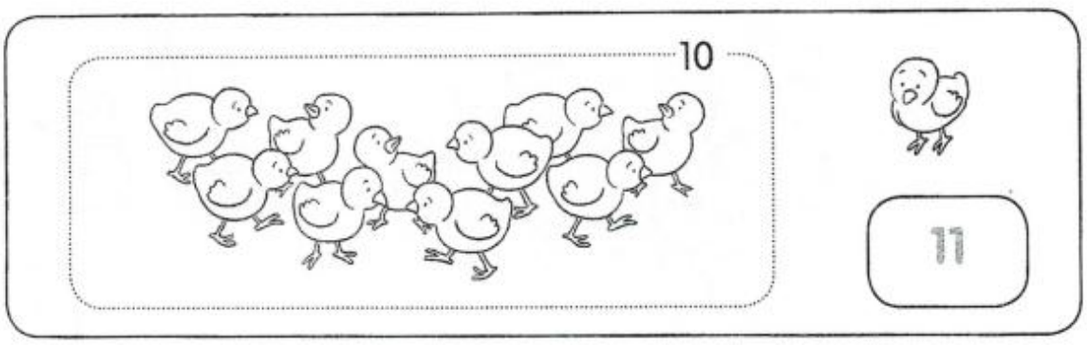

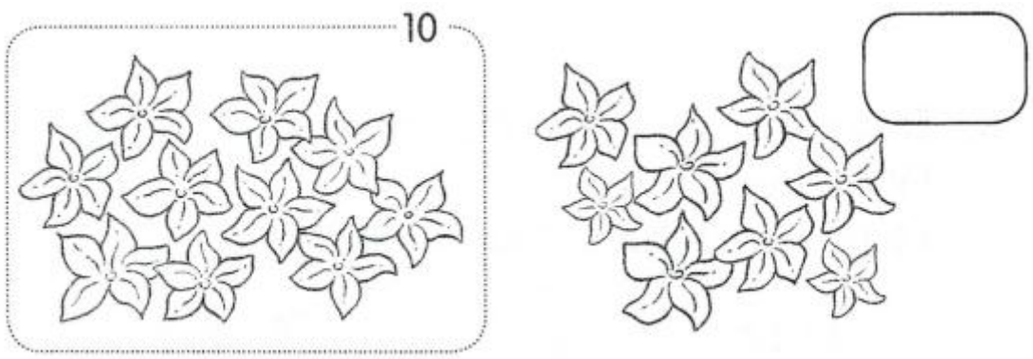

10

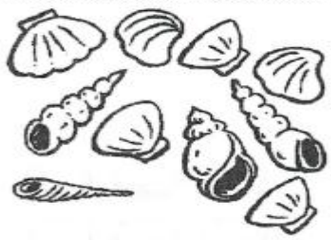

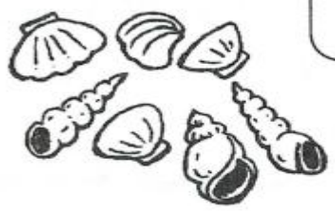

10

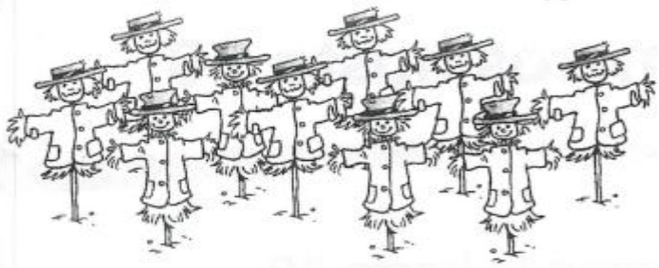

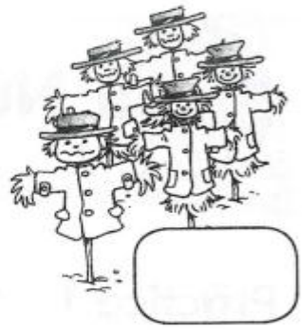

10

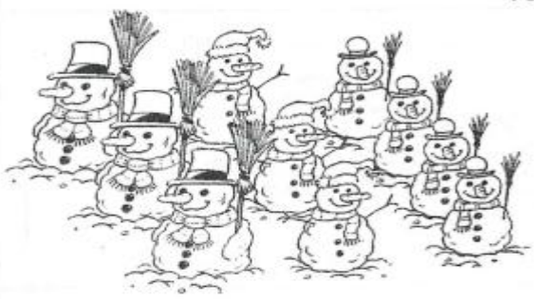

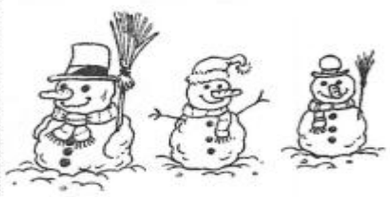

10

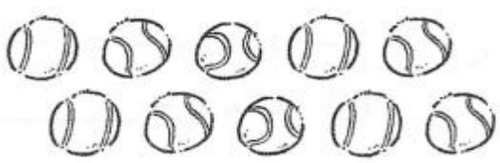

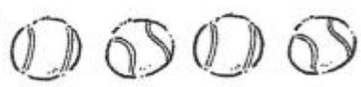

10

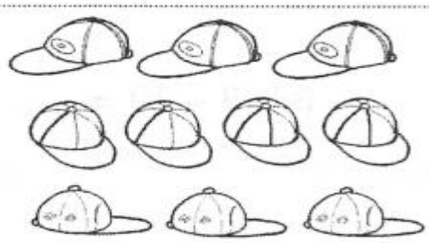

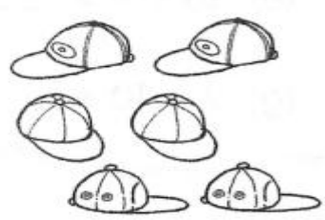

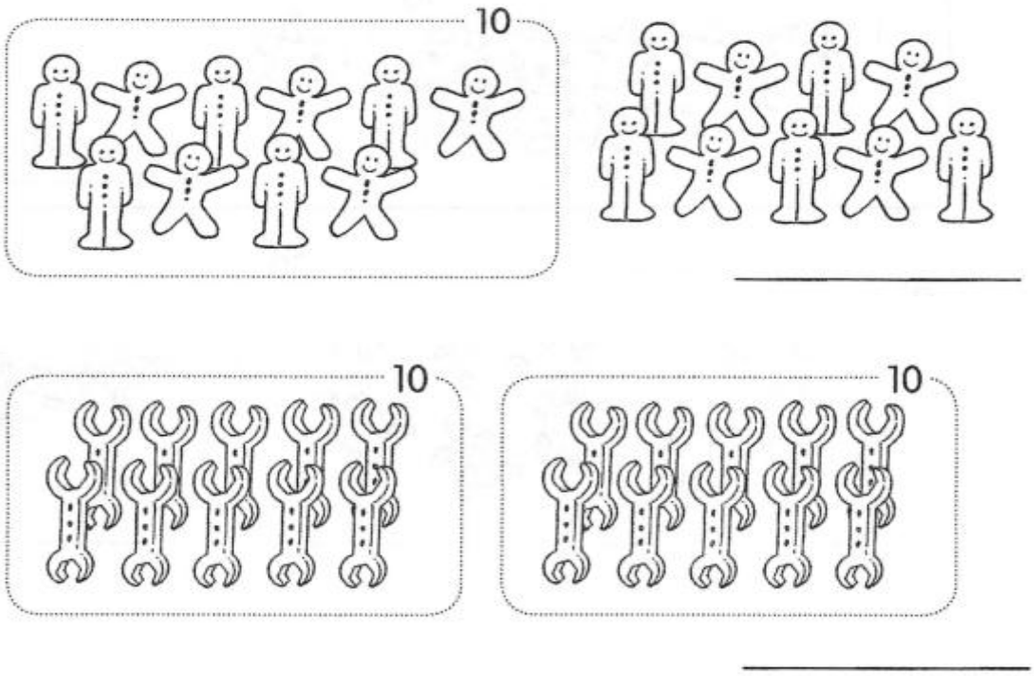

III.

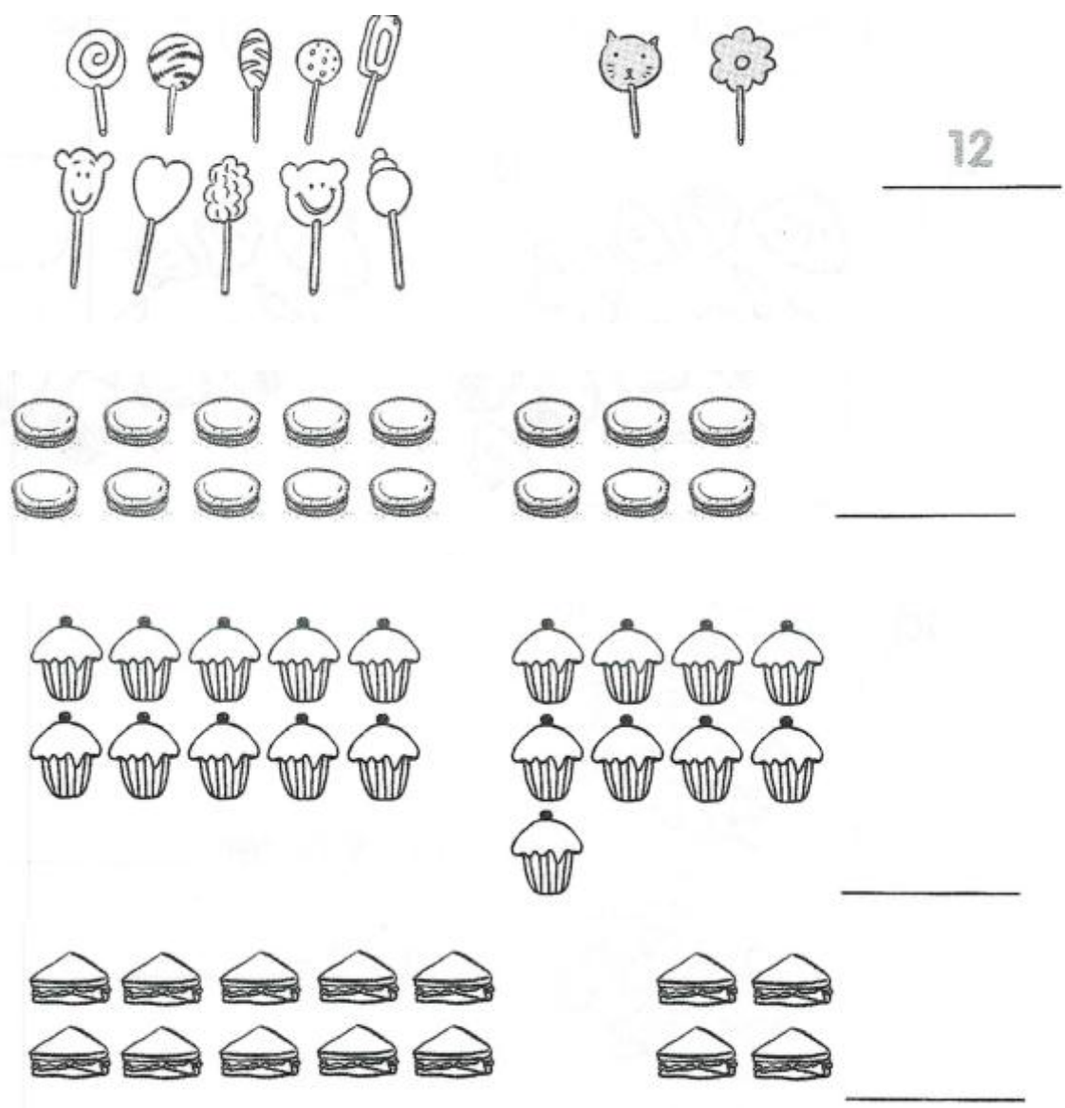

- Encierra en un círculo diez objetos. Pinta el resto y escribe la cantidad total de objetos.